Table of Contents

About the Author iii

Introduction iv

Exercises 1

Answers 86

Free resource from www.criticalthinking.com. Commercial redistribution prohibited

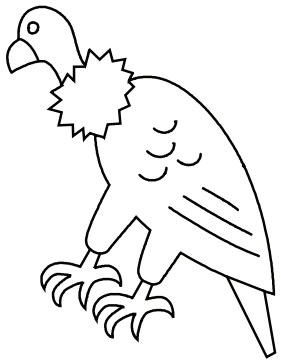

Buzzard

There were 52 buzzards sitting in a tree. Two buzzards flew off, then half the remaining buzzards flew off.

How many buzzards were left in the tree? _____

How many buzzards have to leave the tree before there are only 20 buzzards left in the tree? _____

Complete and color the picture.

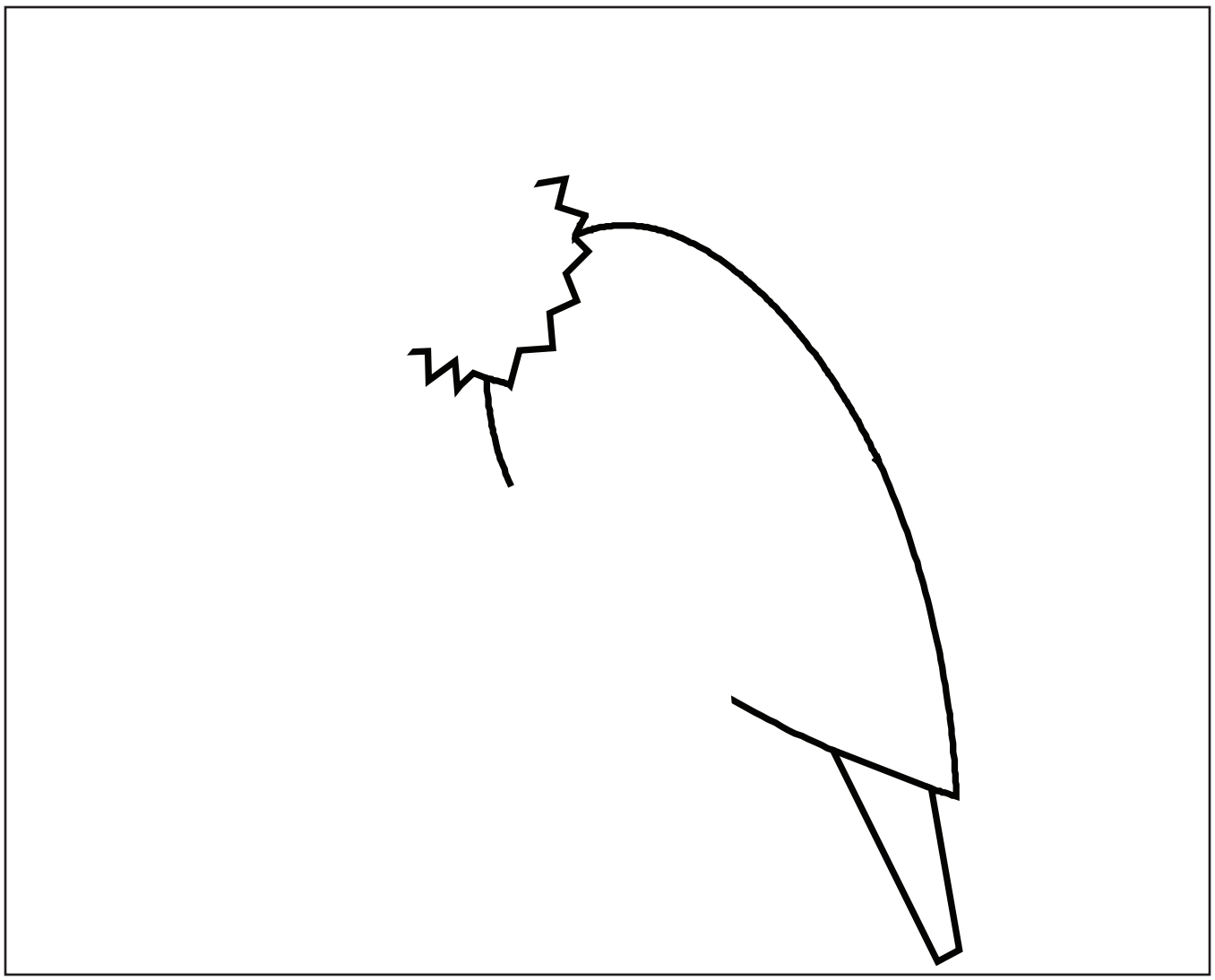

Free resource from www.criticalthinking.com. Commercial redistribution prohibited

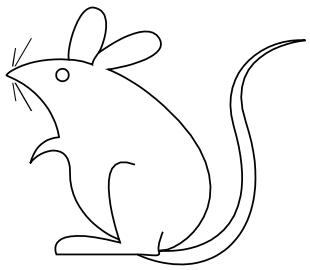

Mouse

Every night the mouse sneaks into the kitchen and looks for cheese. Last week he found some cheese. For one full week, he ate 3 ounces of cheese each night.

Write an addition number sentence that shows how much he ate.

Write a multiplication number sentence that shows how much he ate.

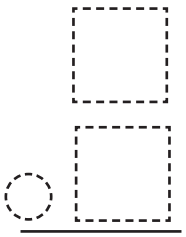

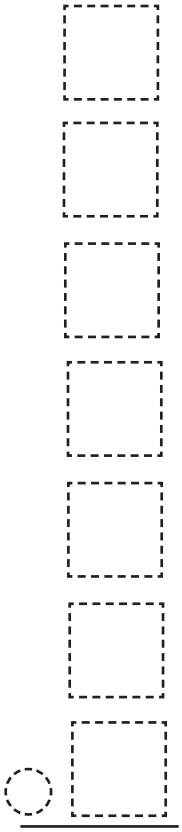

Complete and color the picture.

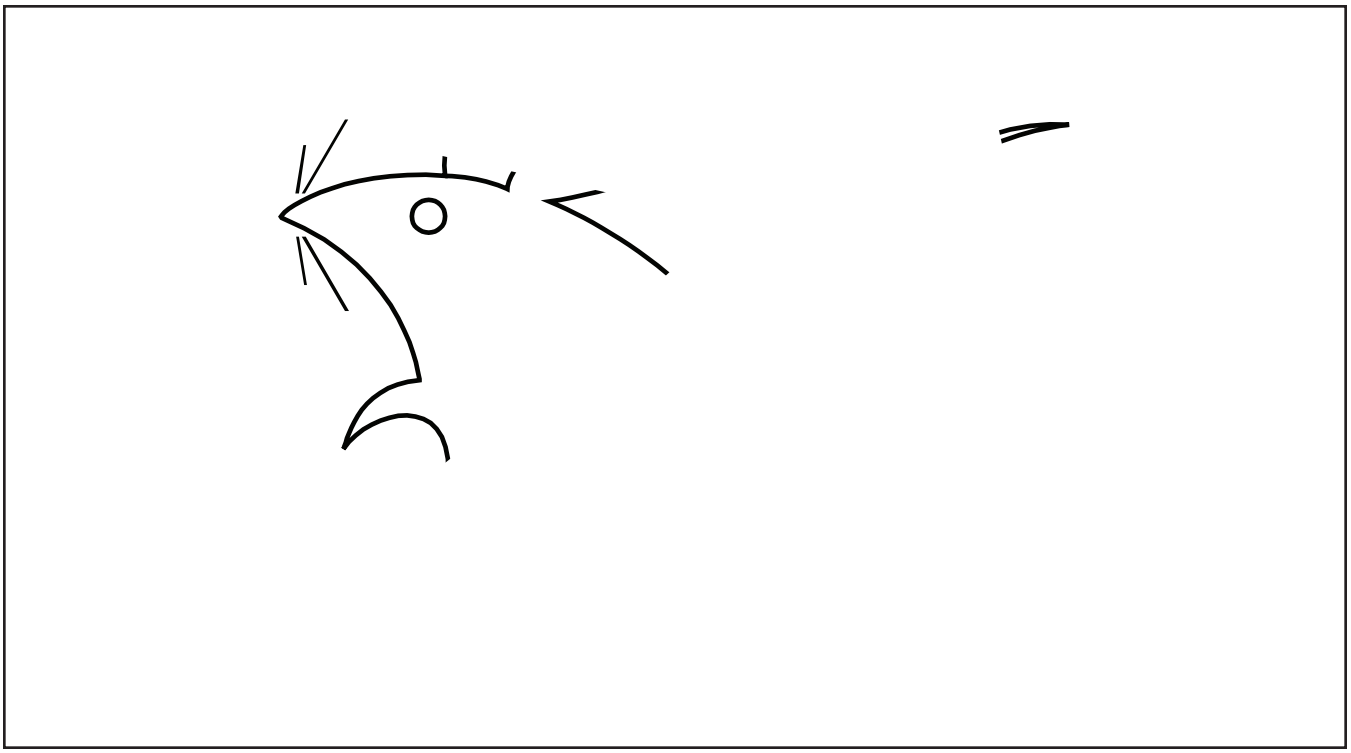

Free resource from www.criticalthinking.com. Commercial redistribution prohibited